sns academy

an International CBSE Finger Print School
Coimbatore

Social studies

GRADE: III **DATE: 13.2.24**

NAME:

10.Globes and Maps

Worksheet -10

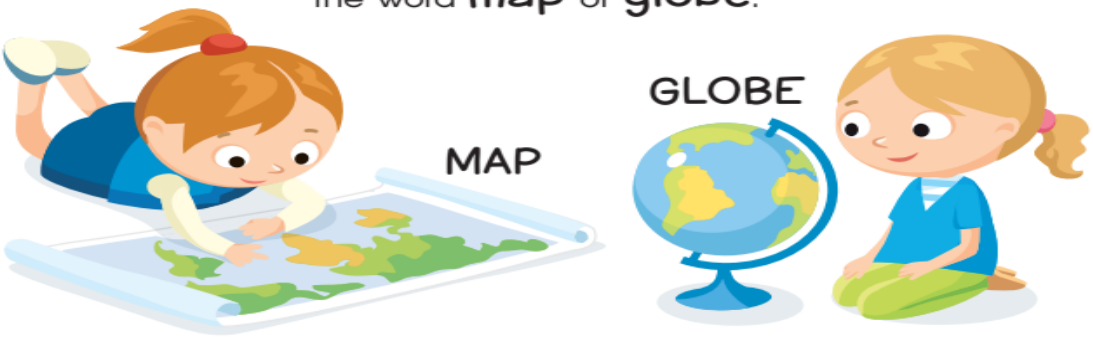

Read the clue and draw a line to the word **map** or **globe**.

Map	shaped like a sphere	Globe
Map	a flat picture	Globe
Map	always shows the whole world	Globe
Map	can help you find a city road	Globe

Position and Direction

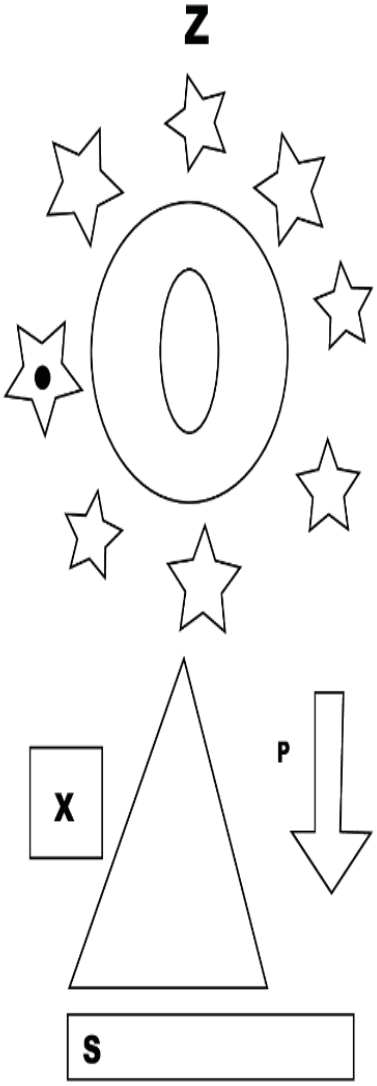

Look at the illustration on the right.
Then circle the correct answers below.

1. The stars are **around** **within** the circle.
2. The X is **outside** **inside** the square.
3. The arrow is on the **left** **right** of the triangle.
4. The arrow is pointing **south** **east** .
5. The oval is **around** **within** the circle.
6. The S is on the **left** **right** side of the rectangle.
7. The Z is **north** **south** of the rectangle.
8. The star with a black dot is **west** **east** of the oval.
9. The triangle is **below** **above** the rectangle.
10. The P is to the **left** **right** of the arrow.

1.Why do we need to rotate the globe to see all parts of the earth?

_____

_____

2.What are the essentials features of a map?

_____

_____

3.People who make maps are called _____

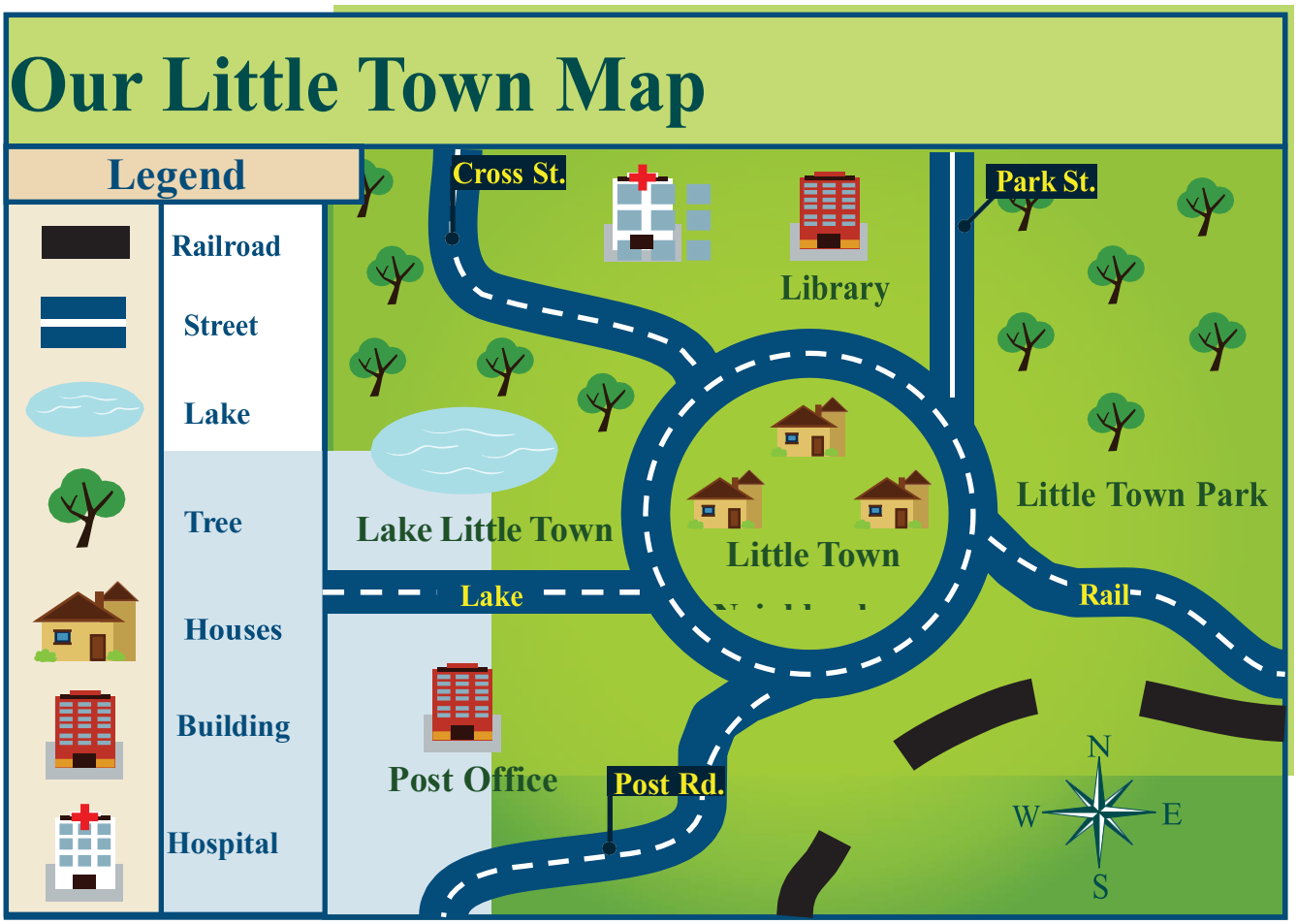

1.What is the title of this map?

_____ .

2.From the post office, is the lake north or south?

_____ .

3.If you are at the library, which direction do you go to the town neighborhood?

_____ .

4.What is west of Little Town Neighborhood?

_____

5.**What building is east of the hospital?**

_____ .